Elmer the Safety Elephant
Safety on Wheels

Name: _____

Can you find and label the 2 identical bicycles?

1.

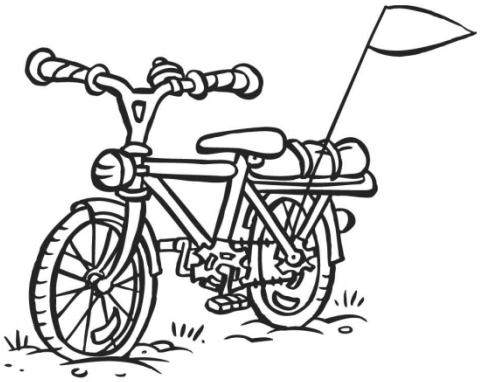

2.

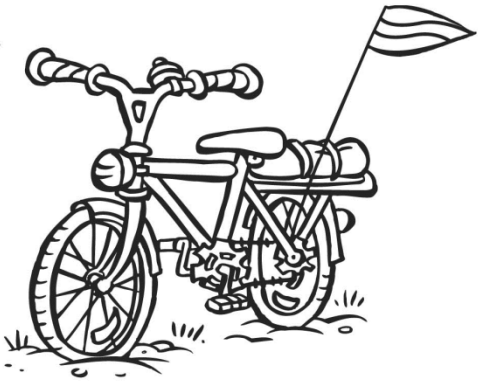

3.

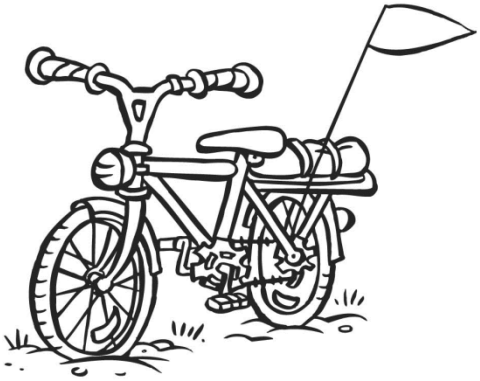

4.

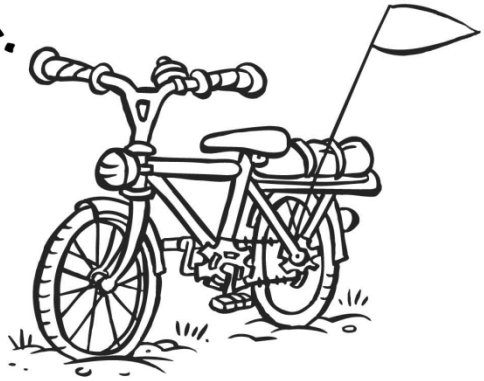

5.

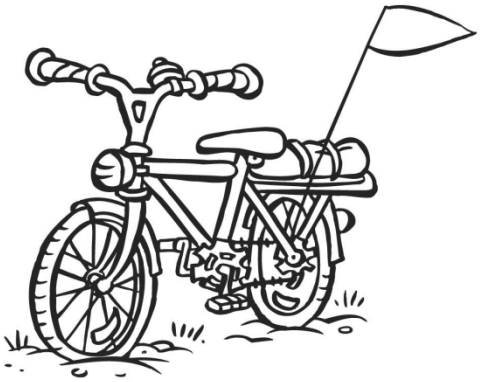

6.

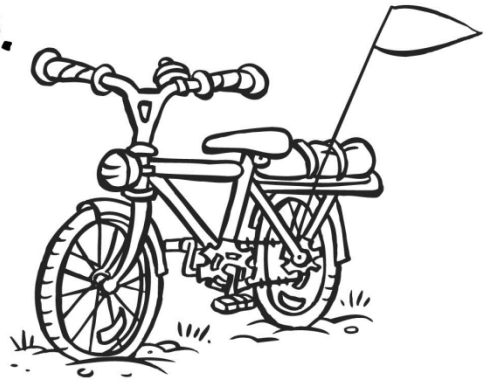

Can you label the rack, reflectors, bell, chain, pedals, tires, light and safety flag?

IDENTICAL BIKES ARE #1 AND #5.

© Canada Safety Council 2015
® Elmer the Safely Elephant is a registered trademark of the Canada Safety Council.